Atelier de résolution de problèmes

Invente un énoncé de problème qui corresponde au schéma proposé puis résous-le

1

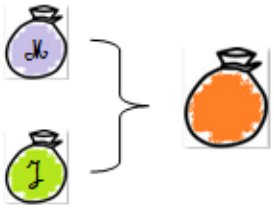

2

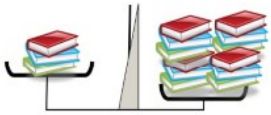

- Inventer un énoncé de problème -